ACTIVITY 5.2

Using words from the tables in 5.1, suggest a description for each of the diagrams below:

Diagram	Formula	Description
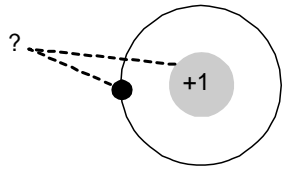	H	
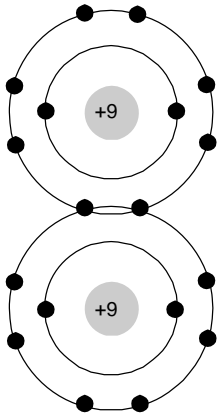	$F_2(g)$	
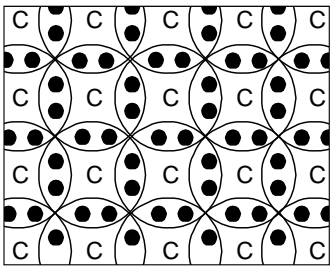	C(s)	
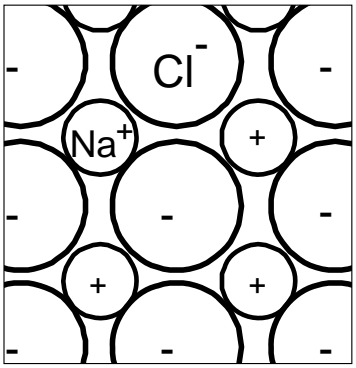	NaCl(s)	

Diagram	Formula	Description
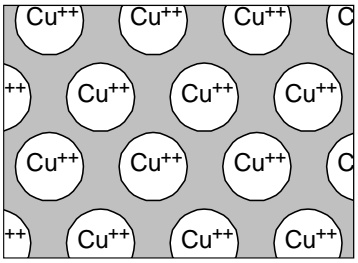	Cu(s)	
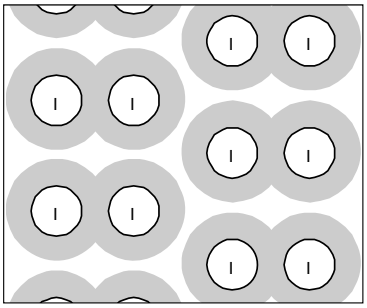	I_2(s)	
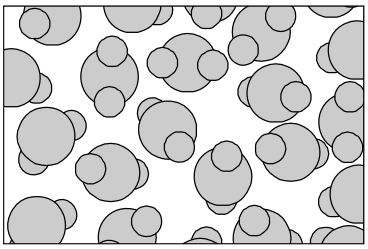	H_2O(l)	
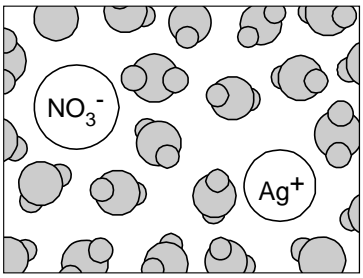	$AgNO_3$(aq)	